Name : _____ Score : _____

Teacher : _____ Date : _____

Sketch Each Line and Write the Equation

1) 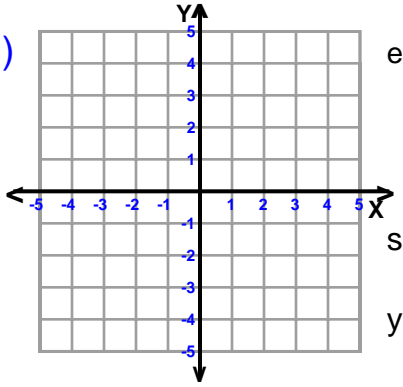

equation _____

slope (m) = $\frac{1}{3}$

y-intercept = - 4

2) 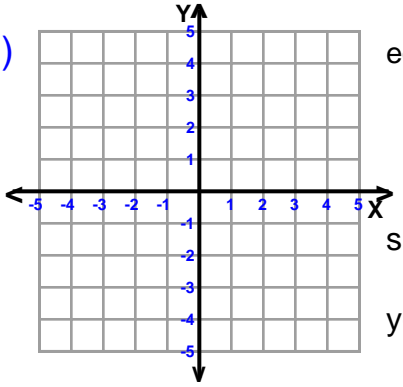

equation _____

slope (m) = $\frac{7}{3}$

y-intercept = 5

3) 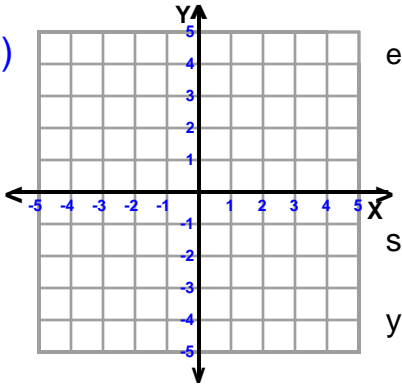

equation _____

slope (m) = $\frac{1}{3}$

y-intercept = 3

4) 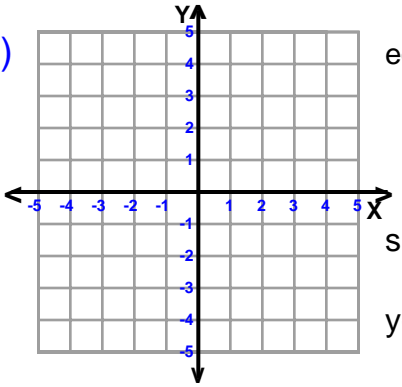

equation _____

slope (m) = $\frac{1}{4}$

y-intercept = - 2

5) 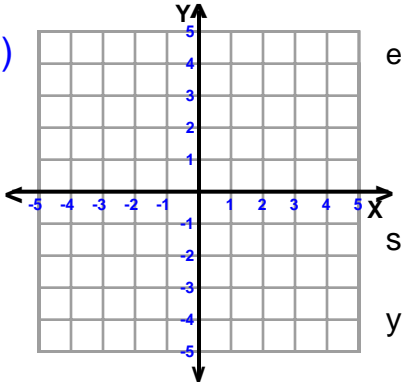

equation _____

slope (m) = 3

y-intercept = 2

6) 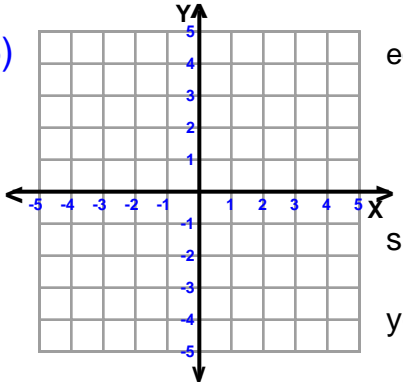

equation _____

slope (m) = 2

y-intercept = - 4

7) 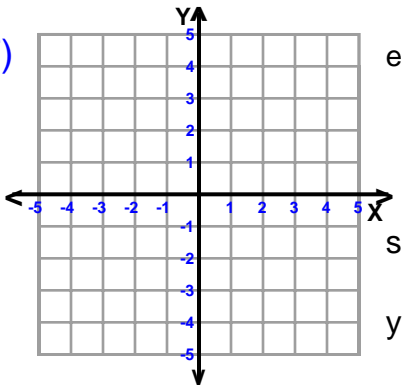

equation _____

slope (m) = - 1

y-intercept = 3

8) 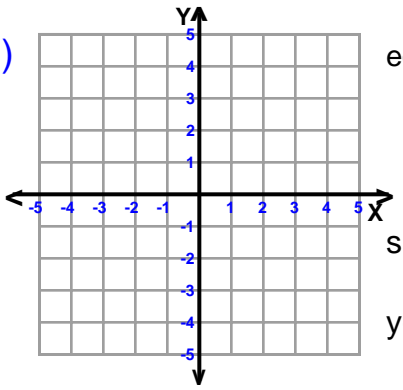

equation _____

slope (m) = $\frac{3}{2}$

y-intercept = 3

Math-Aids.Com

Name : _____ Score : _____

Teacher : _____ Date : _____

Sketch Each Line and Write the Equation

1)

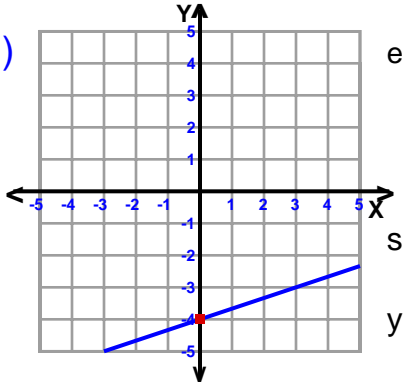

equation $y = \frac{1}{3}x - 4$

slope (m) = $\frac{1}{3}$

y-intercept = - 4

2)

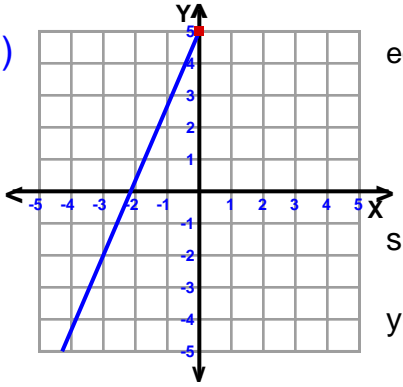

equation $y = \frac{7}{3}x + 5$

slope (m) = $\frac{7}{3}$

y-intercept = 5

3)

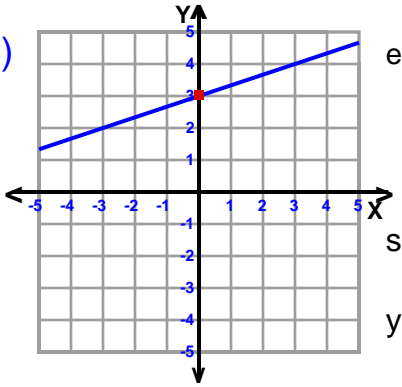

equation $y = \frac{1}{3}x + 3$

slope (m) = $\frac{1}{3}$

y-intercept = 3

4)

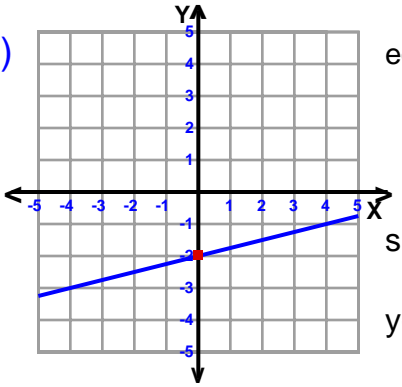

equation $y = \frac{1}{4}x - 2$

slope (m) = $\frac{1}{4}$

y-intercept = - 2

5)

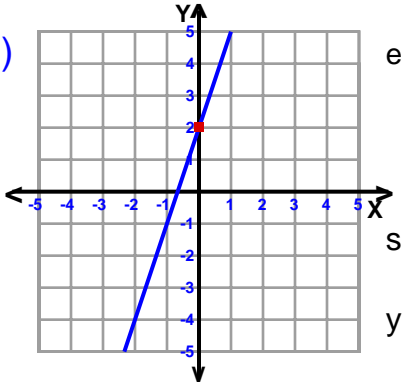

equation $y = 3x + 2$

slope (m) = 3

y-intercept = 2

6)

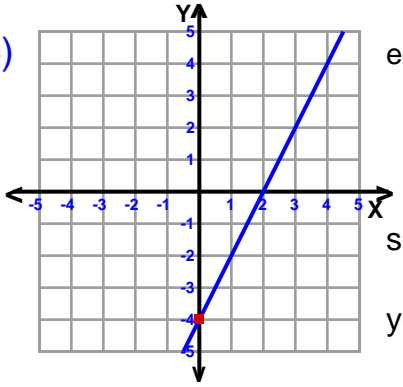

equation $y = 2x - 4$

slope (m) = 2

y-intercept = - 4

7)

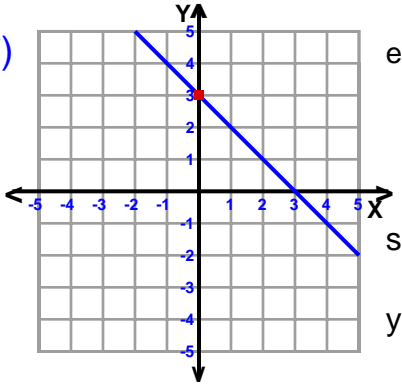

equation $y = -x + 3$

slope (m) = - 1

y-intercept = 3

8)

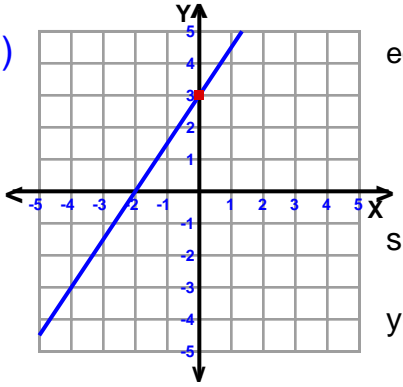

equation $y = \frac{3}{2}x + 3$

slope (m) = $\frac{3}{2}$

y-intercept = 3